Year 3

Properties of Shape

Name _____

1 Circle the letters that have right angles.

T H E N

2 marks

2 Match the objects to the most appropriate units of measure.

Length of an ant	cm
Length of a school hall	mm
Length of a pencil	m

2 marks

3

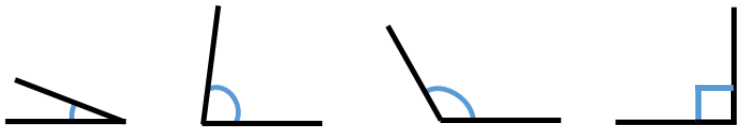

Circle the angles that are less than a right angle.

1 mark

4

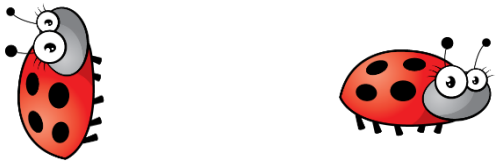

This ladybird is rotated.

Choose the correct word to complete each sentence.

quarter half three-quarter full

The ladybird has made a _____ turn clockwise.

The ladybird has made a _____ turn anti-clockwise.

2 marks

5

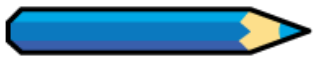

Measure the crayon to the nearest cm.

_____ cm

1 mark

6 Draw a line that is 4 cm and 3 mm long.

1 mark

7

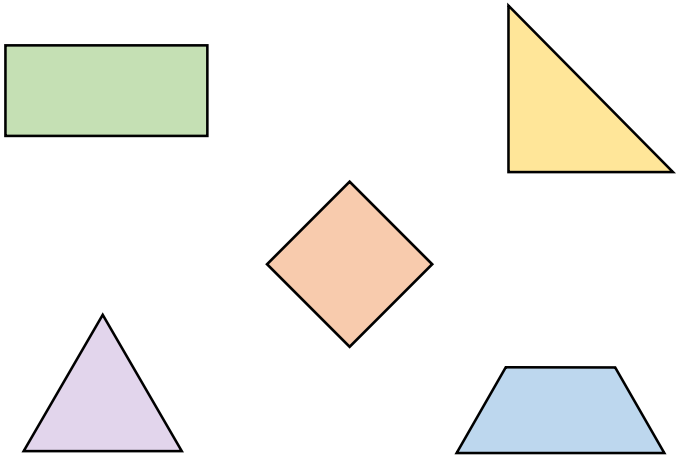

Here are some 2-D shapes.
Circle the shapes that have parallel lines.

2 marks

8 Complete the table.

Shape	Faces	Edges	Vertices
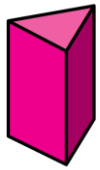 Triangular prism	5		
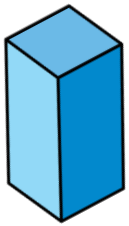 Cuboid		12	

4 marks

Circle how confident you feel with properties of shape.

1 Not confident 2 3 4 5 Very confident